Fourths - ID - Drill #3

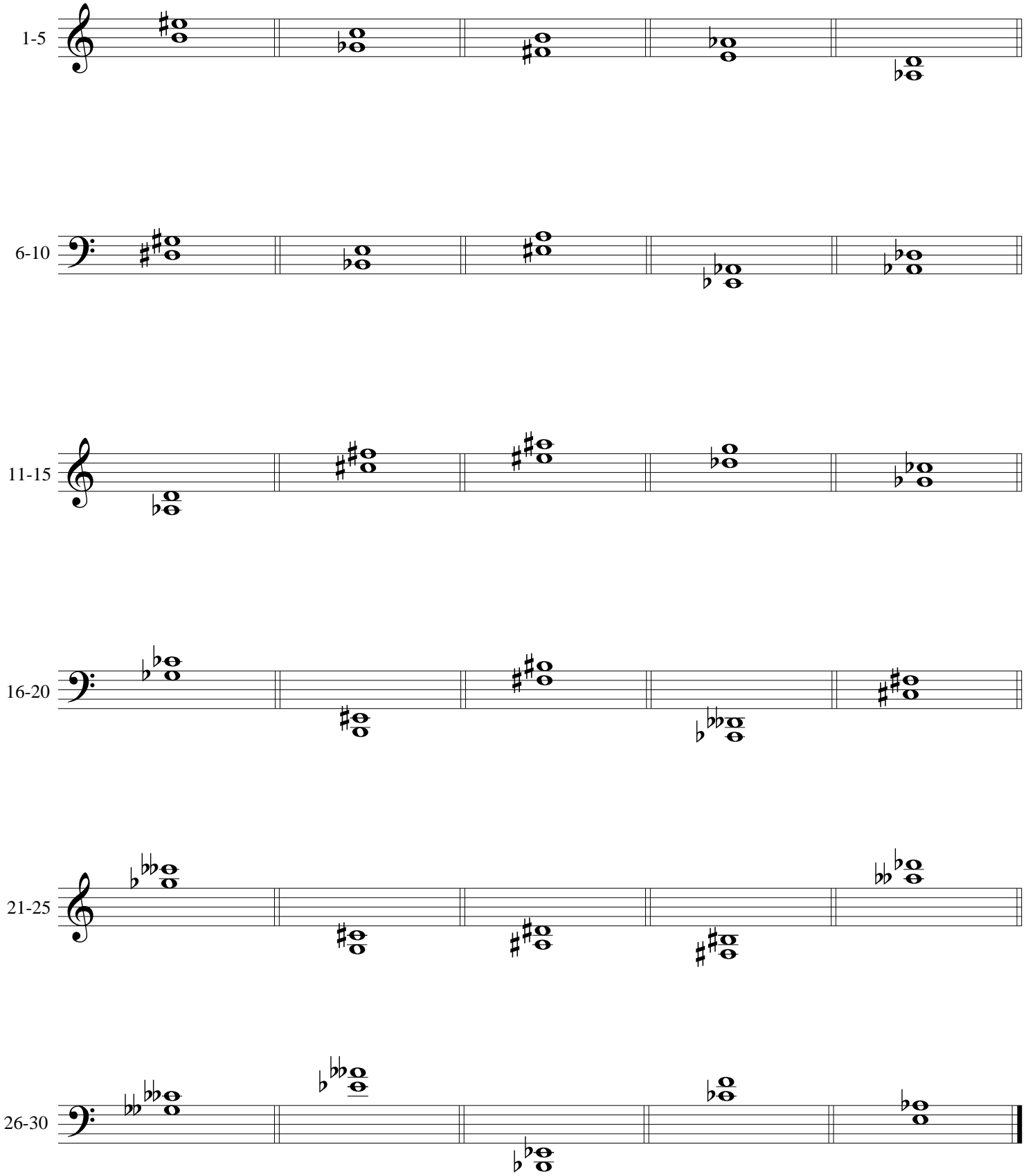

Identify each interval as P (perfect), A (augmented), or d (diminished).