Fourths - ID - Drill #2

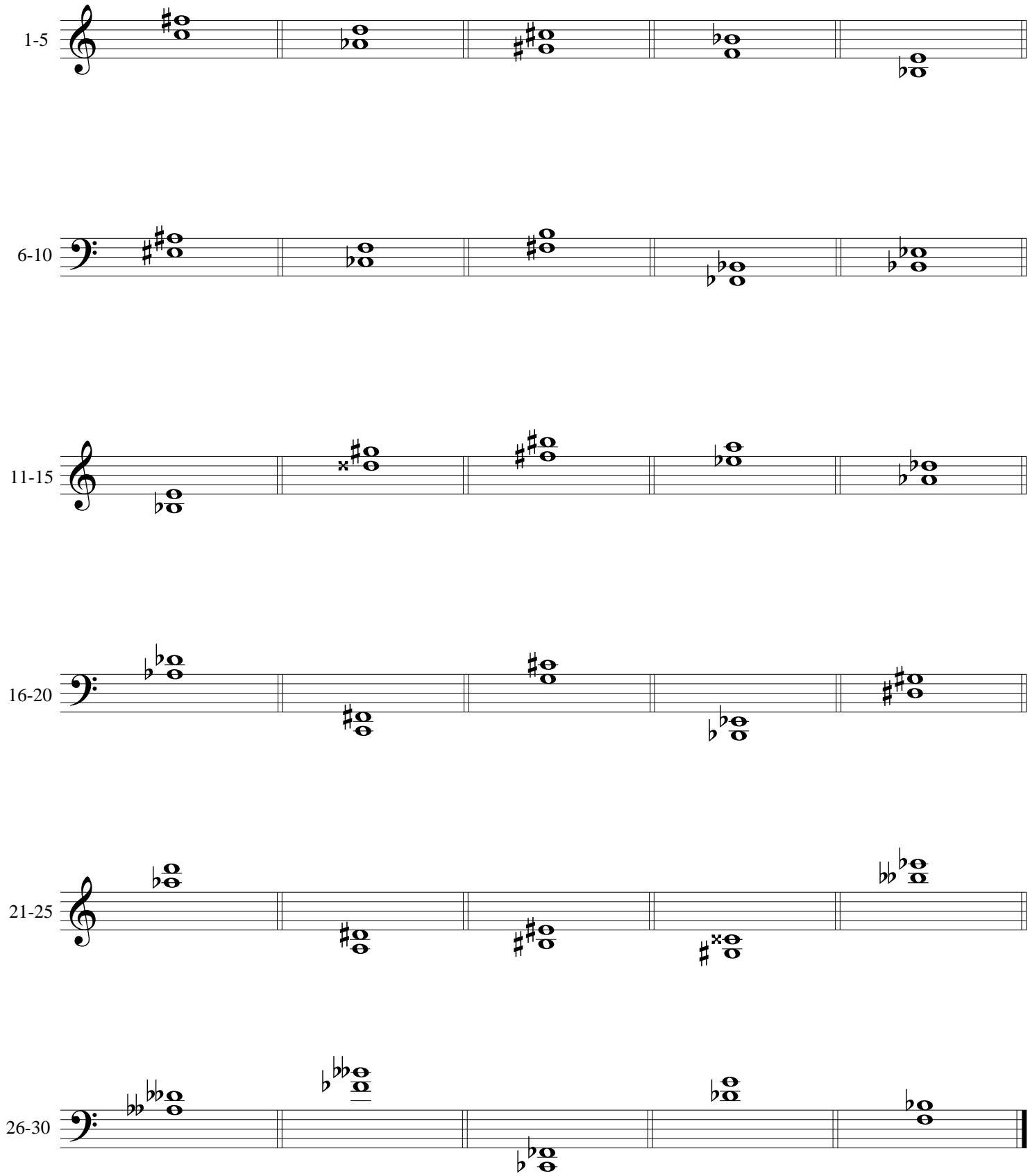

Identify each interval as P (perfect) or A (augmented).