Fourths - ID - Drill #1

Identify each interval as P (perfect) or A (augmented).

1-5

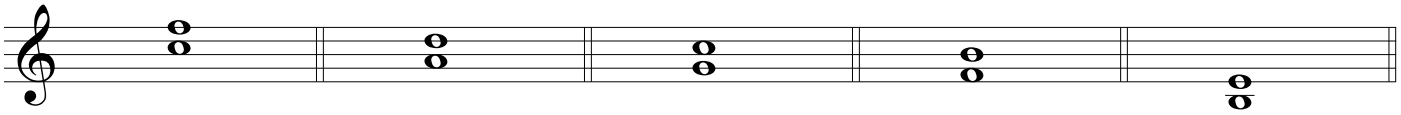

6-10

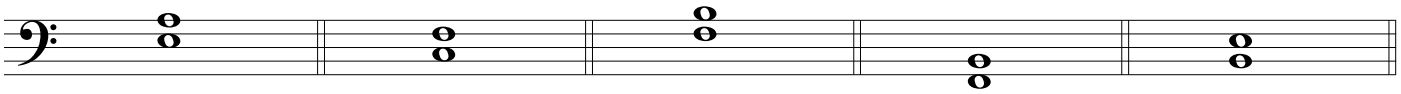

11-15

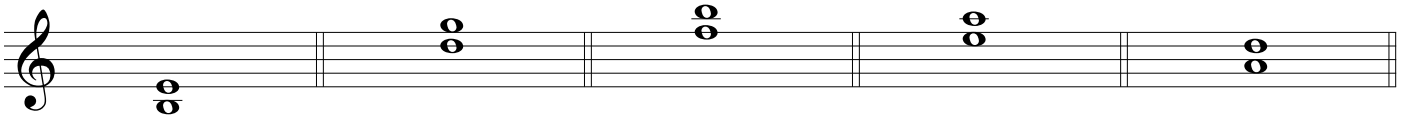

16-20

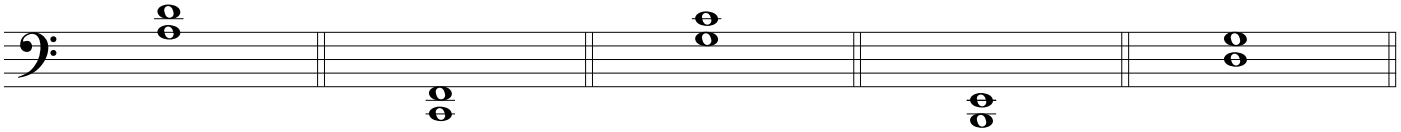

21-25

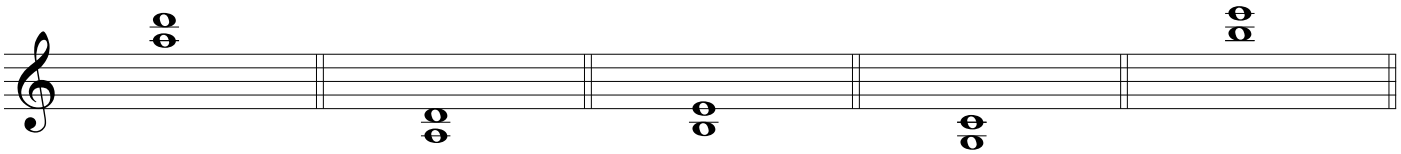

26-30

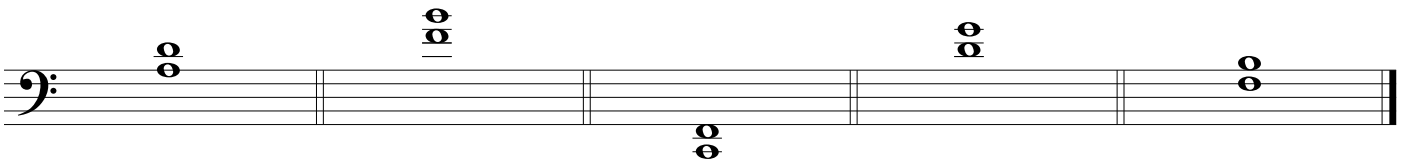