Sevenths - ID - Drill #3

Identify each interval as M (major), m (minor), or d (diminished).

1-5

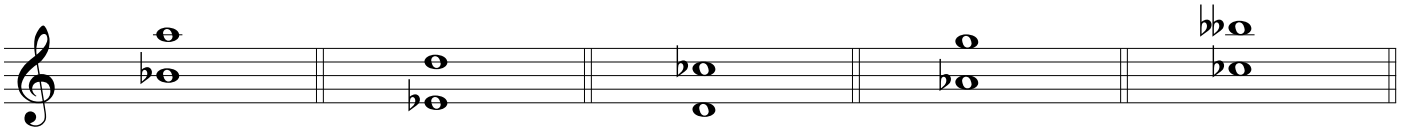

6-10

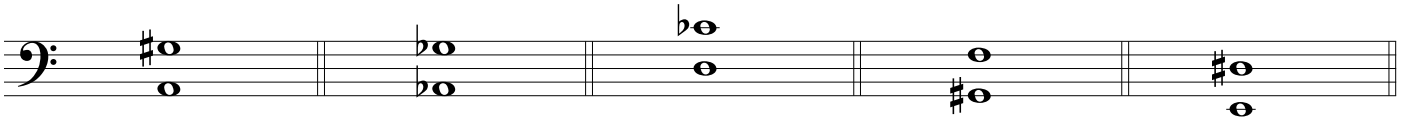

11-15

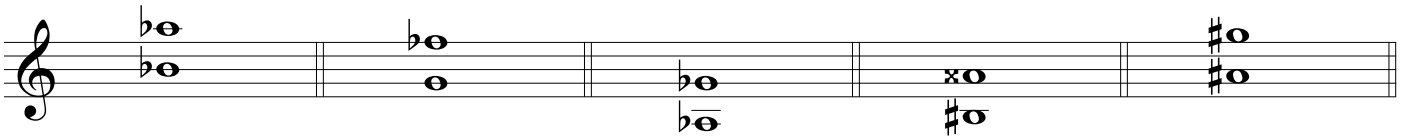

16-20

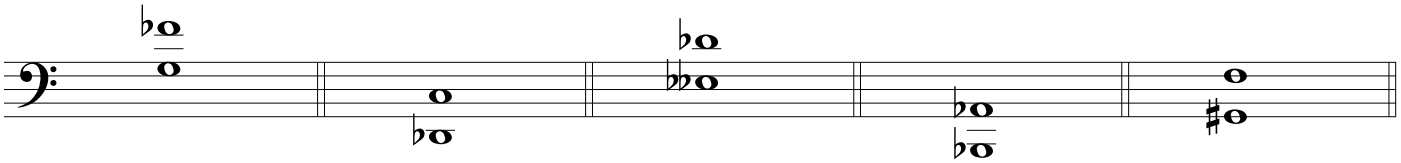

21-25

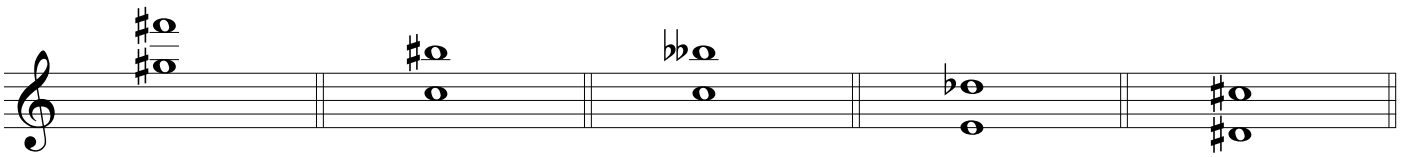

26-30

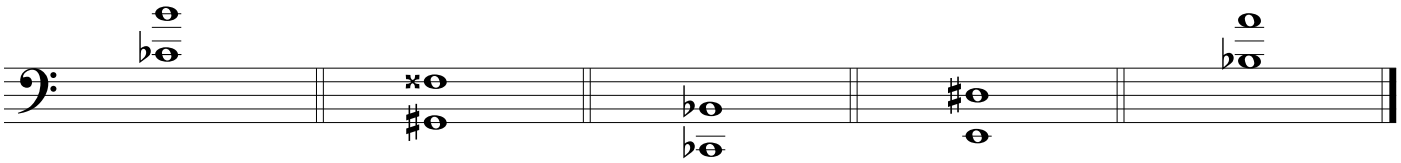