Sevenths - ID - Drill #2

Identify each interval as M (major) or m (minor).

1-5

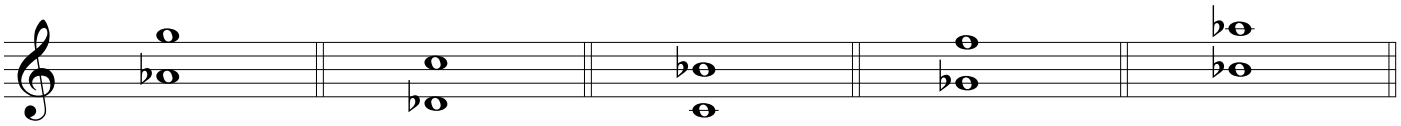

6-10

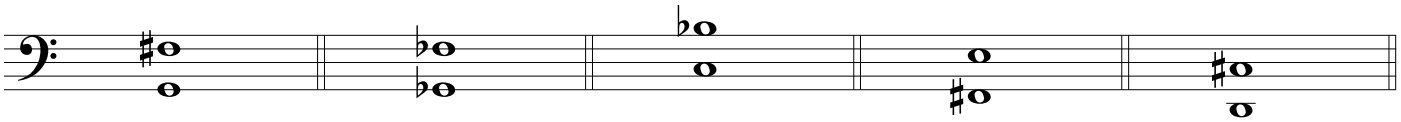

11-15

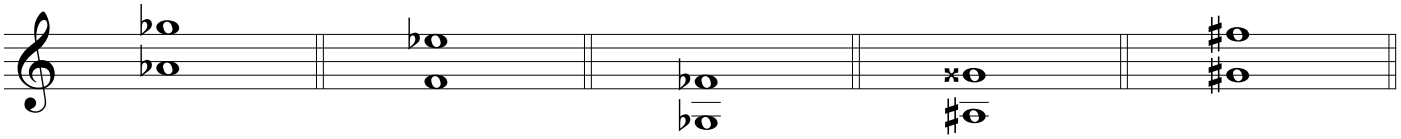

16-20

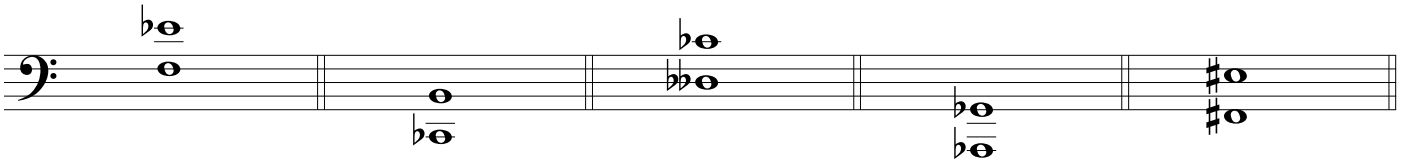

21-25

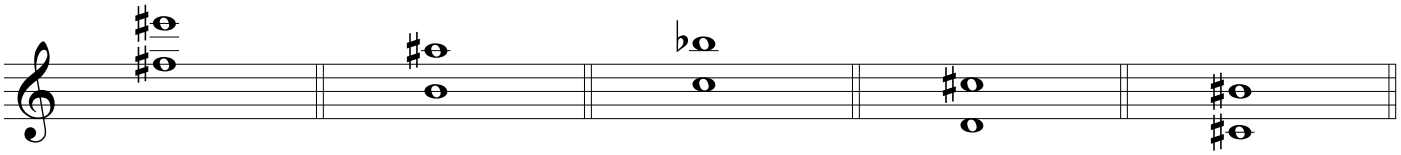

26-30

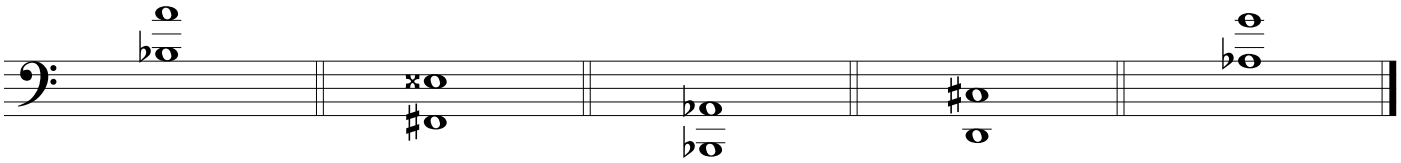